Name _____ Class _____ Date _____

Practice 2-5

Proving Angles Congruent

Find the values of the variables.

1. _____

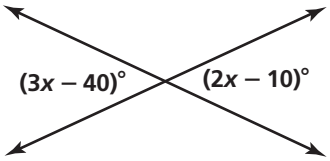

2. _____

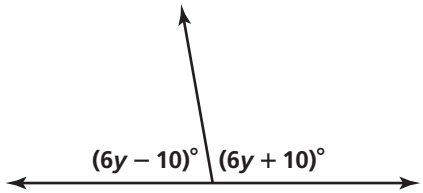

3. _____

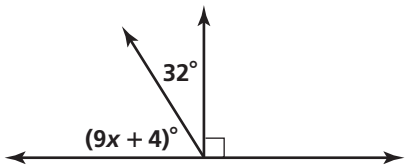

Find the measure of each angle.

4. $\angle A$ is three times as large as its supplement, $\angle B$. _____

5. $\angle A$ is one eighth as large as its complement, $\angle B$. _____

Write three conclusions that can be drawn from each figure.

6. _____

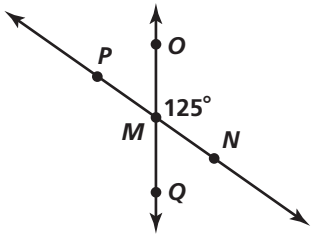

_____

_____

_____

7. _____

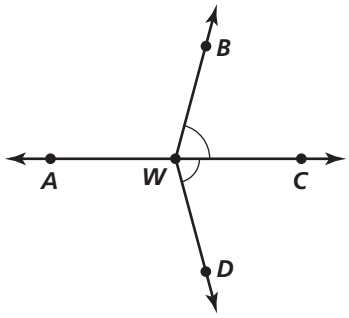

_____

_____

_____

All rights reserved.

© Pearson Education, Inc., publishing as Pearson Prentice Hall.