Name _____ Class _____ Date _____

Practice 3-2

Proving Lines Parallel

Which lines or segments are parallel? Justify your answer with a theorem or postulate.

1. _____

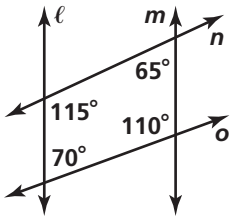

2. _____

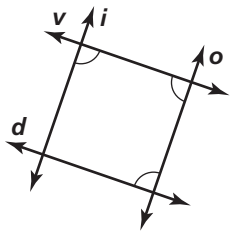

3. _____

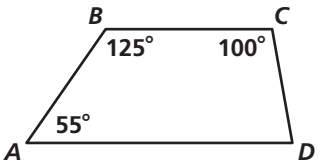

4. _____

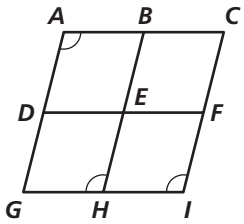

Algebra **Find the value of *x* for which *a* ∥ *t*.**

5. _____

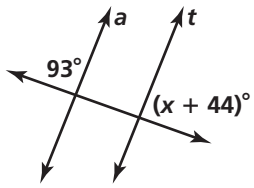

6. _____

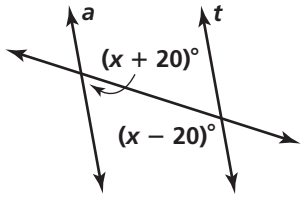

7. _____

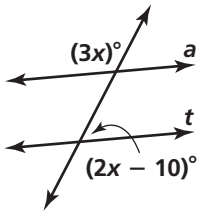

8. _____

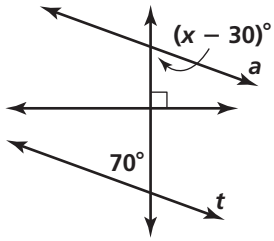

All rights reserved.
© Pearson Education, Inc., publishing as Pearson Prentice Hall.