Name _____ Class _____ Date _____

Practice 6-2

Properties of Parallelograms

Find the value of x in each parallelogram.

1. _____

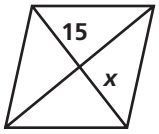

2. _____

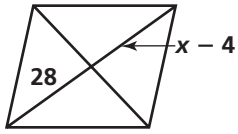

3. _____

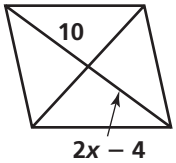

4. _____

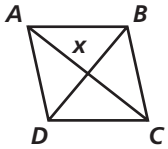

$AC = 24$

5. _____

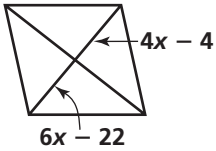

6. _____

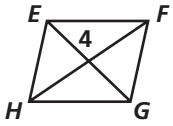

$x = EG$

Find the measures of the numbered angles for each parallelogram.

7. _____

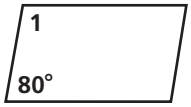

8. _____

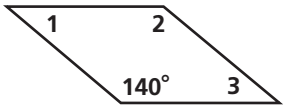

9. _____

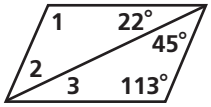

10. _____

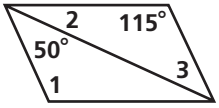

11. _____

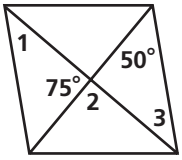

12. _____

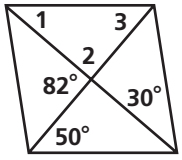

Find the length of $\overline{TI}$ in each parallelogram.

13. _____

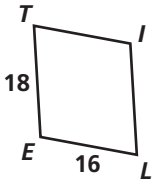

14. _____

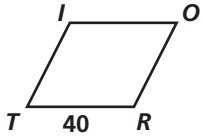

$OR = \frac{7}{8}IO$

15. _____

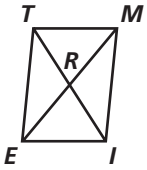

$TR = 14, ME = 31$

All rights reserved.
© Pearson Education, Inc., publishing as Pearson Prentice Hall.