Name _____ Class _____ Date _____

Practice 6-5

Trapezoids and Kites

Find the measures of the numbered angles in each isosceles trapezoid.

1. _____

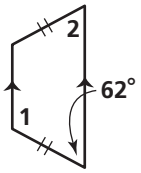

2. _____

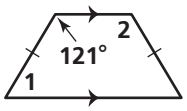

3. _____

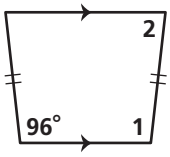

4. _____

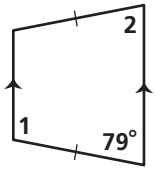

Algebra **Find the value of *x* in each isosceles trapezoid.**

5. _____

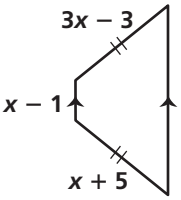

6. _____

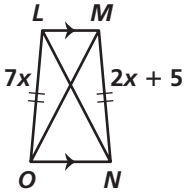

Find the measures of the numbered angles in each kite.

7. _____

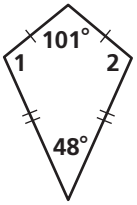

8. _____

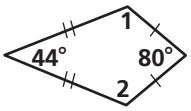

9. _____

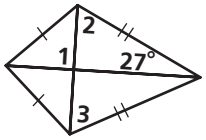

10. _____

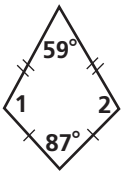

Algebra **Find the value of *x* in each kite.**

11. _____

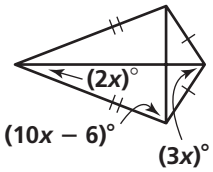

12. _____

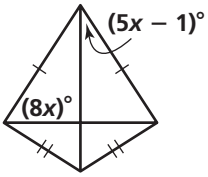

© Pearson Education, Inc., publishing as Pearson Prentice Hall. All rights reserved.