Name _____ Class _____ Date _____

Practice 10-2

Areas of Trapezoids, Rhombuses, and Kites

Find the area of each trapezoid.

1. _____

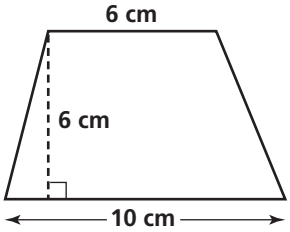

2. _____

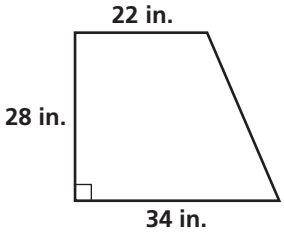

Find the area of each rhombus.

3. _____

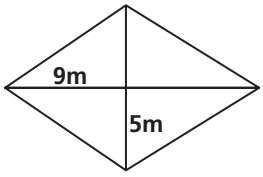

4. _____

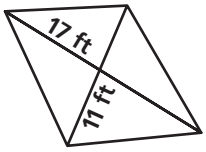

Find the area of each kite.

5. _____

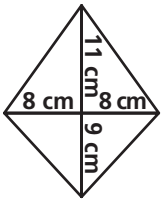

6. _____

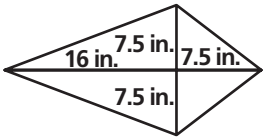

Find the area of each trapezoid to the nearest tenth.

7. _____

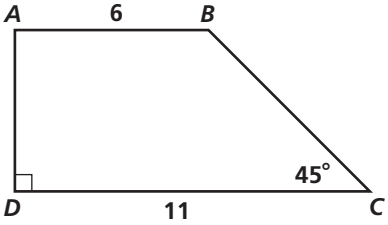

8. _____

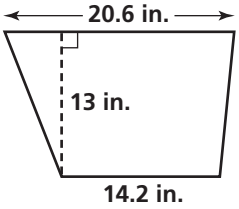

© Pearson Education, Inc., publishing as Pearson Prentice Hall. All rights reserved.