Name _____ Class _____ Date _____

Practice 11-3

Surface Areas of Pyramids and Cones

Find the lateral area of each cone to the nearest whole number.

1. _____

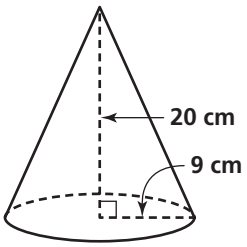

2. _____

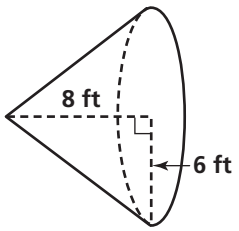

Find the surface area of each cone in terms of π.

3. _____

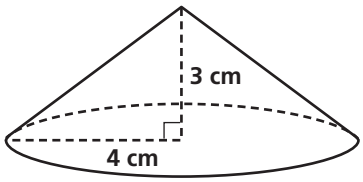

4. _____

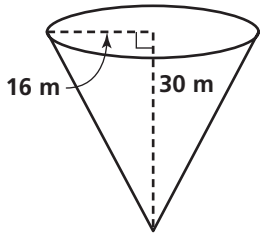

Find the lateral area of each regular pyramid to the nearest tenth.

5. _____

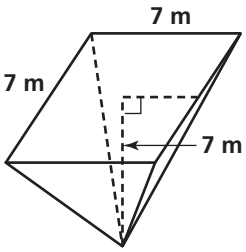

6. _____

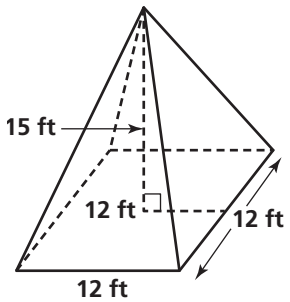

Find the surface area of each regular pyramid to the nearest tenth.

7. _____

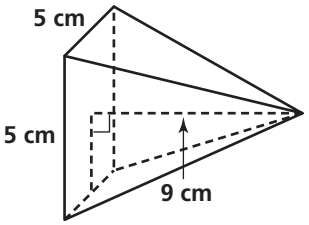

8. _____

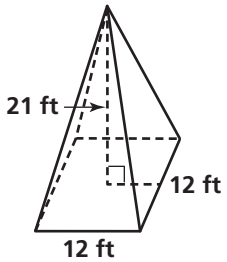

All rights reserved.
© Pearson Education, Inc., publishing as Pearson Prentice Hall.