Name _____ Class _____ Date _____

Practice 11-4

Volumes of Prisms and Cylinders

Find the volume of each cylinder to the nearest tenth.

1. _____

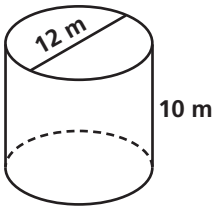

2. _____

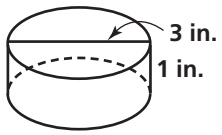

3. _____

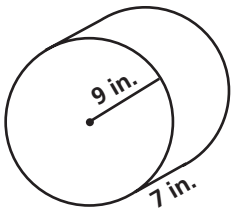

4. _____

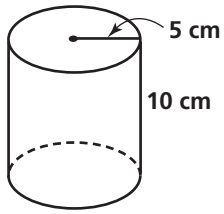

Find the volume of each prism to the nearest whole number.

5. _____

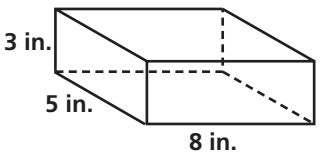

6. _____

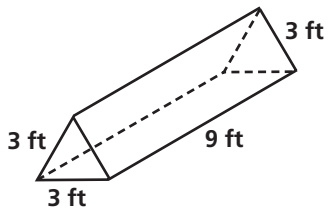

7. _____

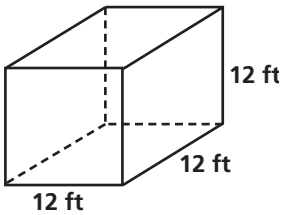

8. _____

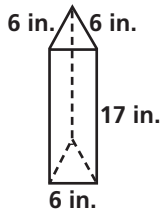

Find the volume of each composite figure.

9. _____

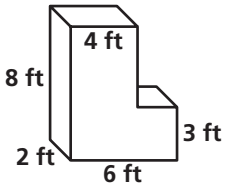

10. _____

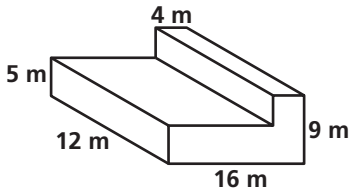

© Pearson Education, Inc., publishing as Pearson Prentice Hall. All rights reserved.