Name _____ Class _____ Date _____

Practice 11-5

Volumes of Pyramids and Cones

Find the volume of each pyramid.

1. _____

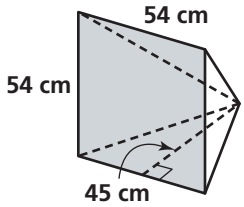

2. _____

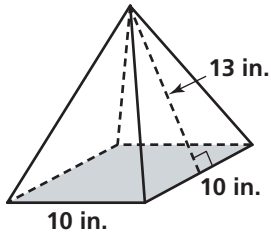

3. _____

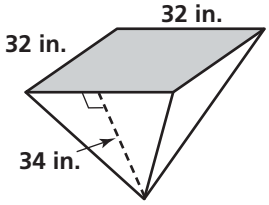

4. _____

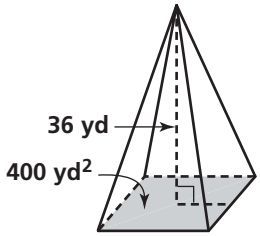

Find the volume of each cone. Round your answers to the nearest tenth.

5. _____

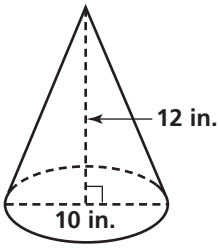

6. _____

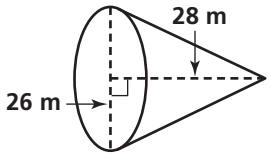

7. _____

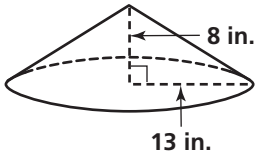

8. _____

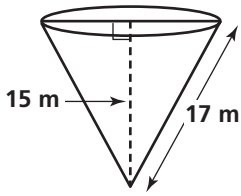

Algebra **Find the value of the variable in each figure.**

9. _____

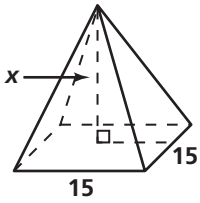

Volume = 1500

10. _____

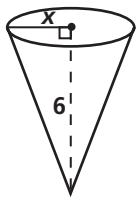

Volume = 8π

© Pearson Education, Inc., publishing as Pearson Prentice Hall. All rights reserved.